Printed Pages – 7

# 320414 (20)

**BE (4th Semester)**

**Examination, April-May 2021**

**Branch : Civil**

## CIVIL ENGINEERING DRAWING

***Time Allowed : Four Hours***

***Maximum Marks : 80***

***Minimum Pass Marks : 28***

**Note :** Attempt all question. All questions carry equal marks. Part (a) is compulsory in each question and attempt any one part from rest two parts.

## UNIT - I

Q. 1. (a) Define sanitation. 2

(b) Write short notes on : 14

(i) Aspects

(ii) Prospects

(iii) Circulation

(iv) Grouping

(v) Elegance

(vi) Privacy

(vii) Flexibility.

(c) Explain site selection and requirements of Hostel building with line plan. 14

## UNIT - II

Q. 2. (a) Differentiate between plan and line plan. 2

(b) Draw a complete plan showing all details for a building which line plan is given in Fig. 1. 14

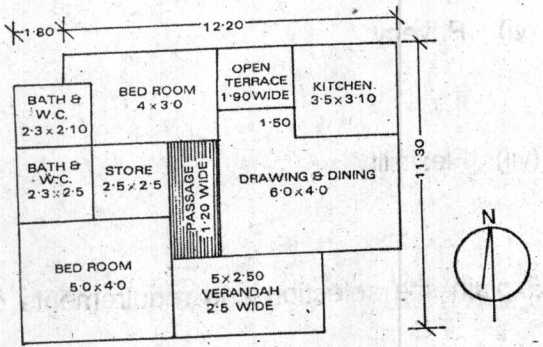


Take height of roof 4.0m.

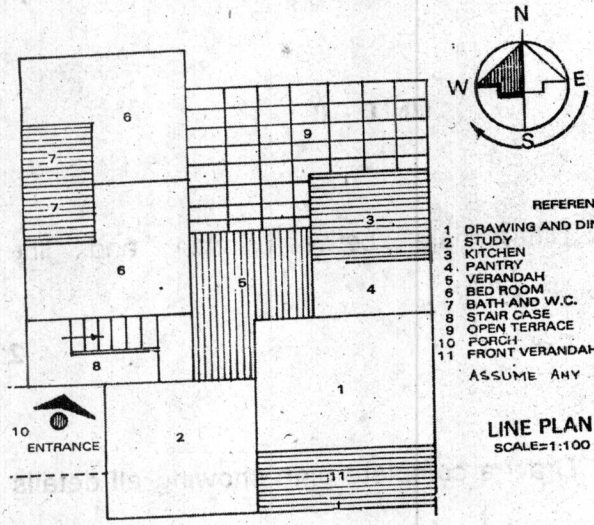


**REFERENCE**

| | | |
|---|---|---|
| 1 | DRAWING AND DINING | =6·00 x 4·50m |
| 2 | STUDY | =5·00 x 4·50m |
| 3 | KITCHEN | =4·50 x 3·00m |
| 4 | PANTRY | =4·5 x 1·80m |
| 5 | VERANDAH | =3·00m WIDE |
| 6 | BED ROOM | =5·50 x 4·50m |
| 7 | BATH AND W.C. | =2·50 x 2·00m |
| 8 | STAIR CASE | =5·50 x 2·20m |
| 9 | OPEN TERRACE | =3·00m WIDE |
| 10 | PORCH | =5·50 x 3·00m |
| 11 | FRONT VERANDAH | =2·00m WIDE |

ASSUME ANY MISSING DATA

**LINE PLAN**
SCALE=1:100

RESIDENTIAL BUILDING

FIGURE 1

(c)

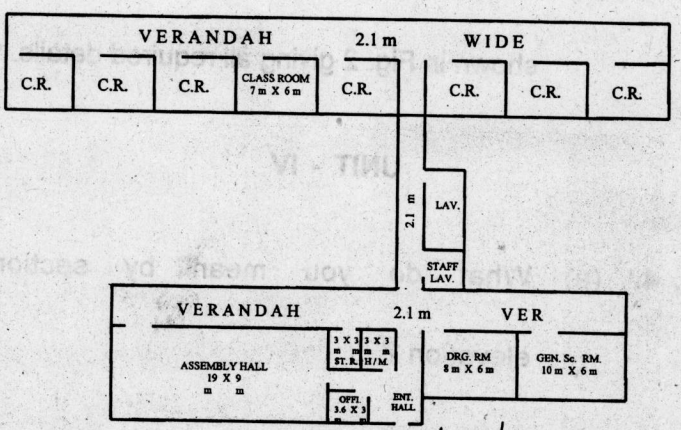

Draw a complete plan showing all details for a building which line plan is given in Fig. 2 **14**

Assume height of roof = 4.0 m.

MIDDLE SCHOOL

Figure No. 2

## UNIT - III

**Q. 3.** (a) What do you mean by front elevation of building ? **2**

(b) Draw complete front elevation of a building showing in Fig. 1 giving all details. **14**

(c) Draw complete front elevation of a building shown in Fig. 2 giving all required details. **14**

## UNIT - IV

**Q. 4.** (a) What do you mean by sectional elevation ? **2**

(b) Draw complete sectional elevation of a building shown in Fig. 1 showing maximum details. **14**

(c) Draw complete sectional elevation of a building shown in Fig. 2 showing maximum details. **14**

## UNIT - V

**Q. 5.** (a) List elements of perspective drawing any 5. **2**

(b) Draw plan, elevation and side sectional elevation of panelled shutter. **14**

(c) Draw plan, elevation and side sectional elevation of half glazed and half panelled windows. **14**